1. Write the number of tens and ones. Then write the total.

a.

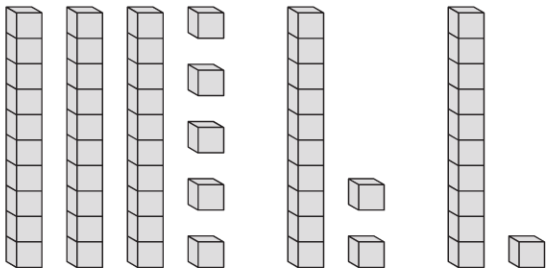

_____ tens _____ ones is _____

b.

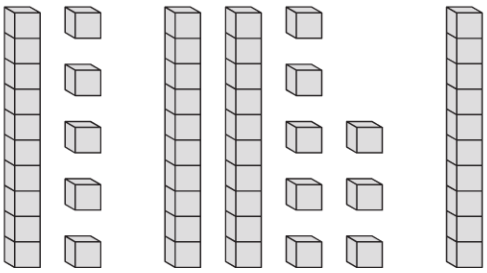

_____ tens _____ ones is _____

2. Color blue one part in each. Then write the numbers.

a.

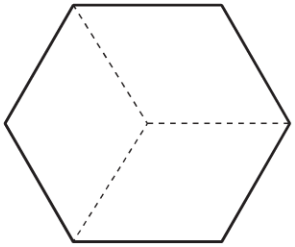

Number of blue parts _____

Total number of parts _____

b.

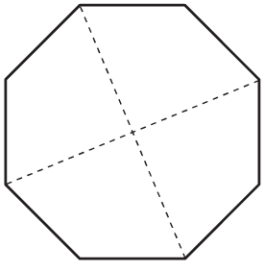

Number of blue parts _____

Total number of parts _____

3.

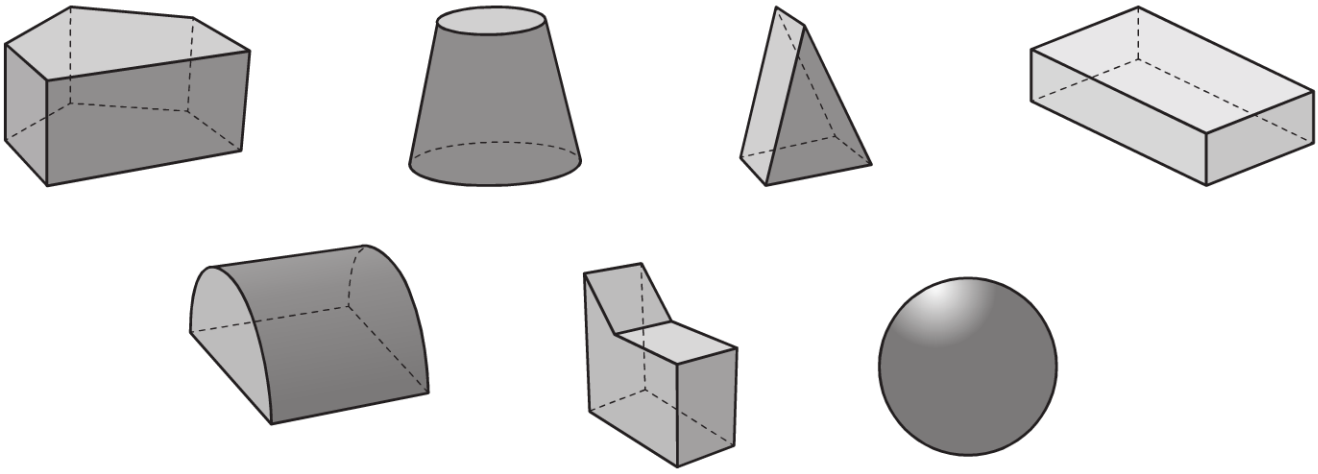

Loop each polyhedron.

© ORIGO Education.